ACE 11-14 p. 37

Grid & Table Paper

Name_____

Date_____ Per_____

1. $y = 1.5x$

x	y
-3	
-2	
-1	
0	
1	
2	
3	

a. rate of change _____

b. increasing decreasing neither

c. y-intercept _____

12. $y = -3x + 10$

x	y
-3	
-2	
-1	
0	
1	
2	
3	

a. rate of change _____

b. increasing decreasing neither

c. y-intercept _____

Name_____

Date_____ Per_____

Grid & Table Paper

13. $y = -2x + 6$

x	y
-3	
-2	
-1	
0	
1	
2	
3	

a. rate of change _____

b. increasing decreasing neither

c. y-intercept _____

14. $y = 2x + 5$

x	y
-3	
-2	
-1	
0	
1	
2	
3	

a. rate of change _____

b. increasing decreasing neither

c. y-intercept _____